Nom : .....

Date : .....

Les angles

1/ Indique la nature des angles ci-dessous :

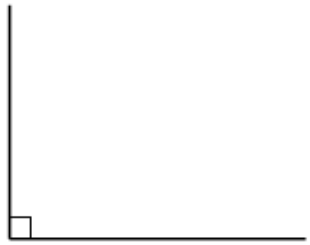	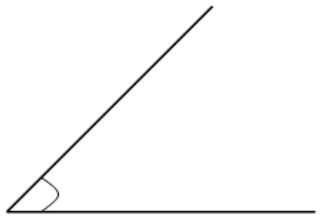	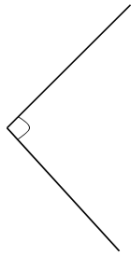
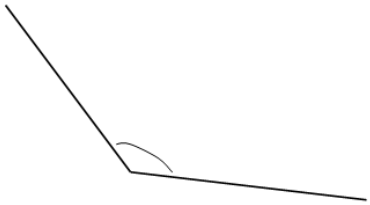	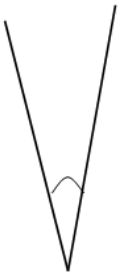	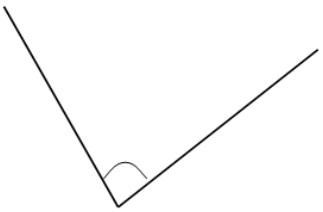

2/ Trace :

angle obtus	angle aigu	angle droit	angle plat

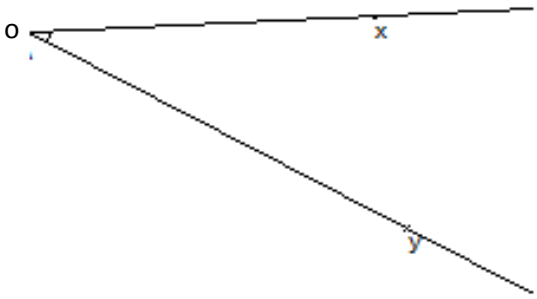

3/ Observe la figure et complète le tableau

Nature de l'angle	Nom des côtés	le sommet
.....	.....	.....